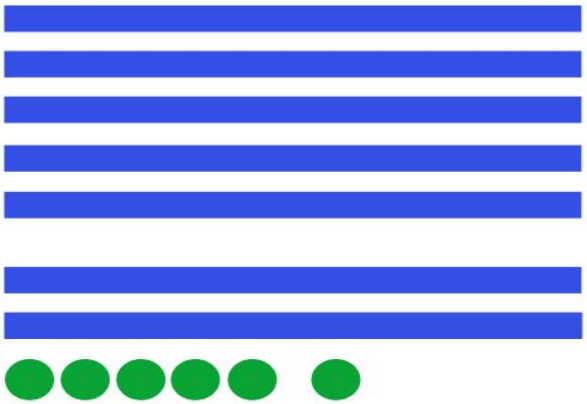

So **schreibe** ich Zahlen

der Zehner der Einer

7	6

70 + 6 = 76

Die Zahl 76 hat 7 Zehner und 6 Einer.

September 2022 © SchuMaS