Rechenwege

bei der Addition

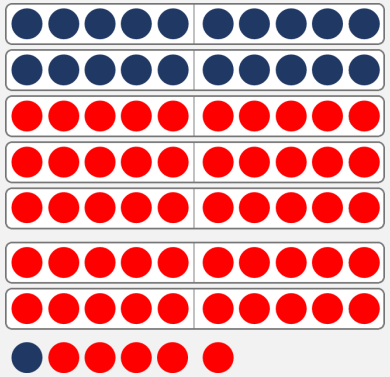

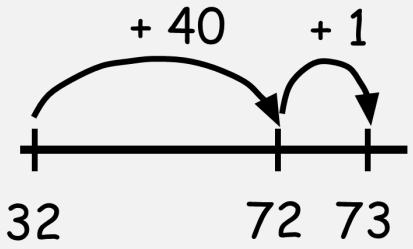

21 + 55 = 76

21 + 50 = 71

71 + 5 = 76

vor

November 2022 © SchuMaS

Rechenwege

bei der Addition

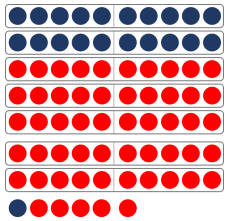

Überlege:
Welches Bild passt?
Begründe.
Klicke an.

21 + 55 = 76

21 + 50 = 71

71 + 5 = 76

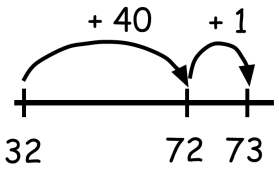

vor

November 2022 © SchuMaS

$$27 + 42 = 69$$

$$27 + 40 = 67$$

$$67 + 2 = 69$$

Überlege:
Welches Bild passt?
Begründe.
Klicke an.

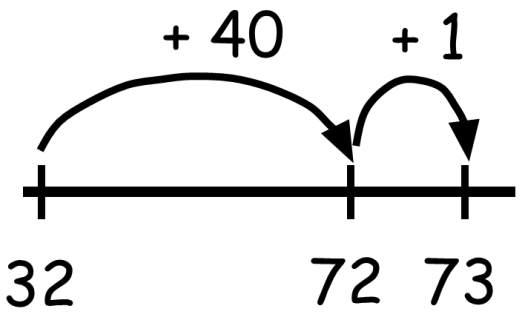

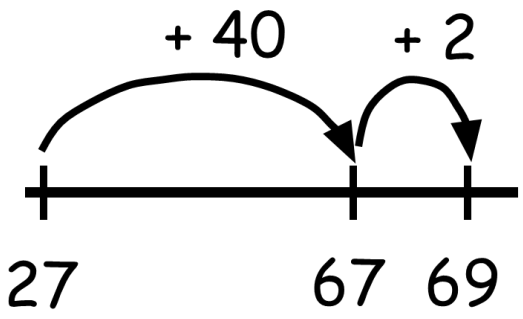

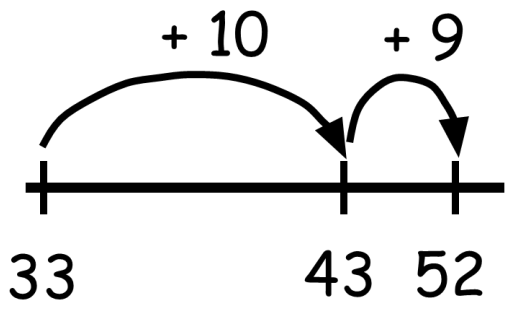

November 2022 © SchuMaS

Versuch es nochmal!

zurück

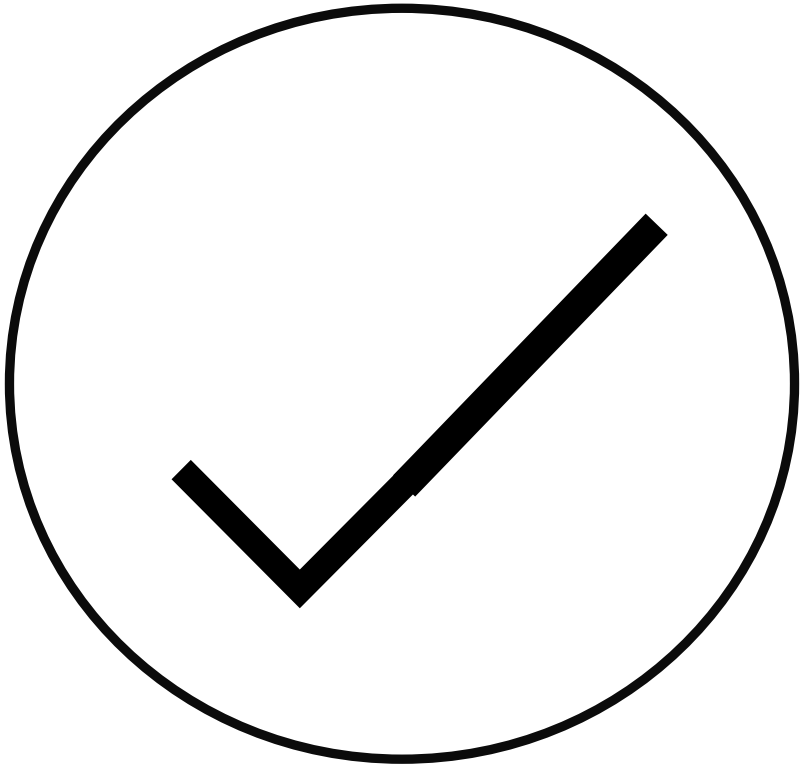

Prima!

zurück vor

$$25 + 25 = 50$$

$$25 + 20 = 45$$

$$45 + 5 = 50$$

Überlege:
Welches Bild passt?
Begründe.
Klicke an.

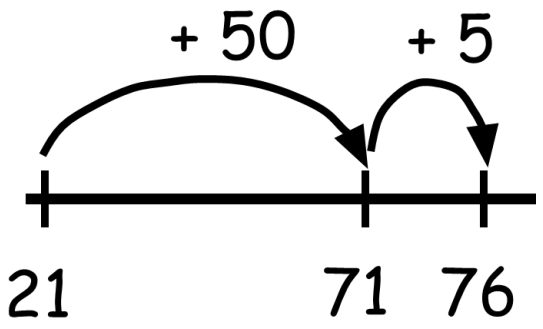

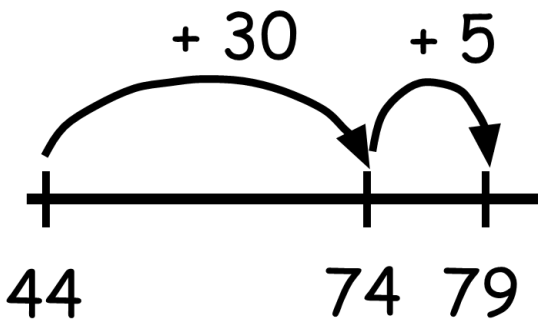

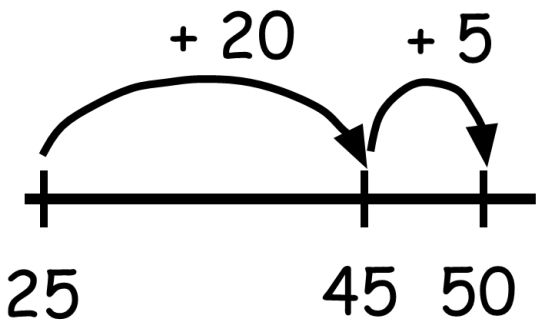

November 2022 © SchuMaS

Versuch es nochmal!

zurück

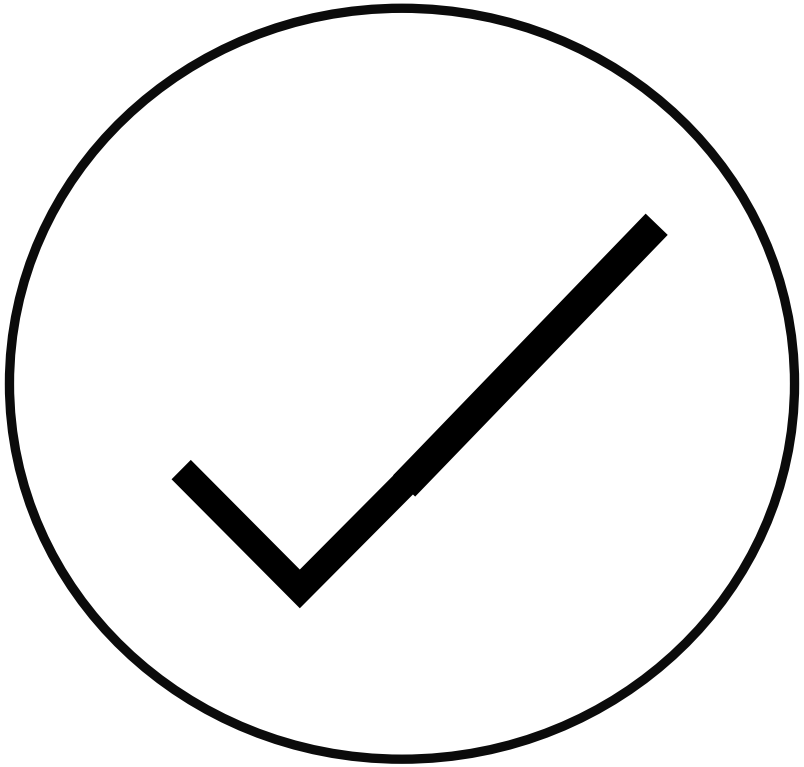

Prima!

zurück vor

$$16 + 19 = 35$$

$$10 + 10 = 20$$

$$6 + 9 = 15$$

Überlege:
Welches Bild passt?
Begründe.
Klicke an.

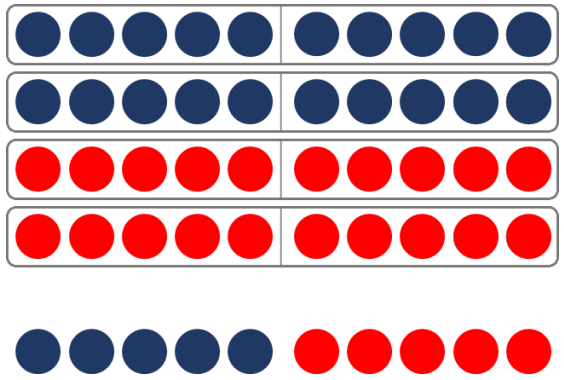

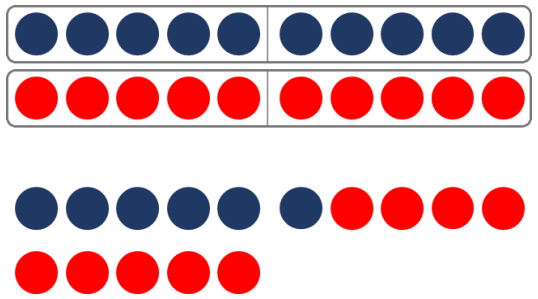

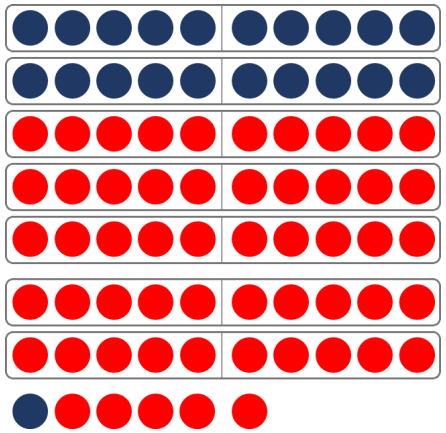

November 2022 © SchuMaS

Versuch es nochmal!

zurück

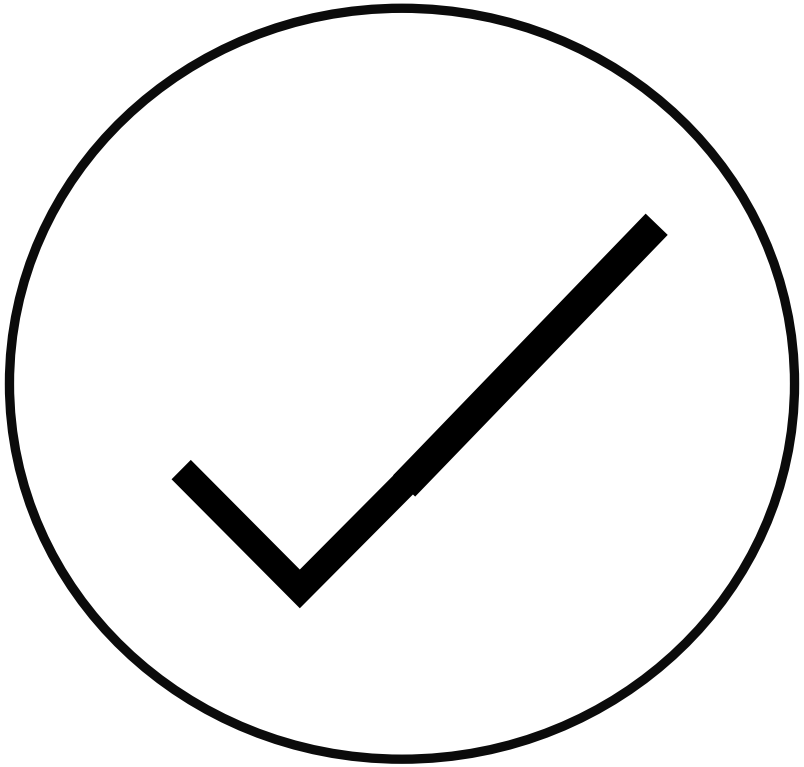

Prima!

zurück vor

$$33 + 19 = 52$$

$$30 + 10 = 40$$

$$3 + 9 = 12$$

Überlege:
Welches Bild passt?
Begründe.
Klicke an.

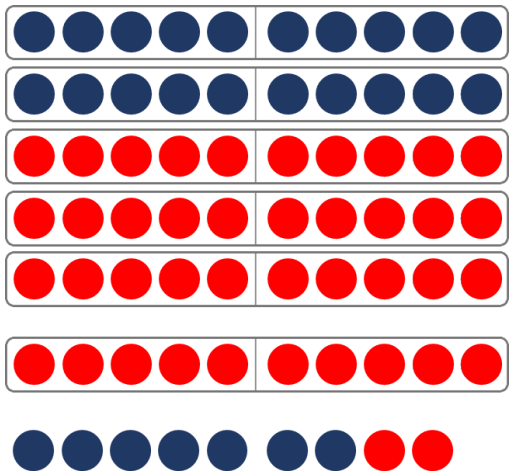

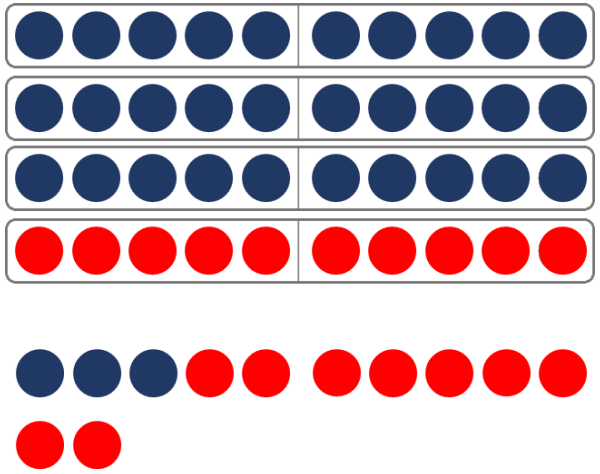

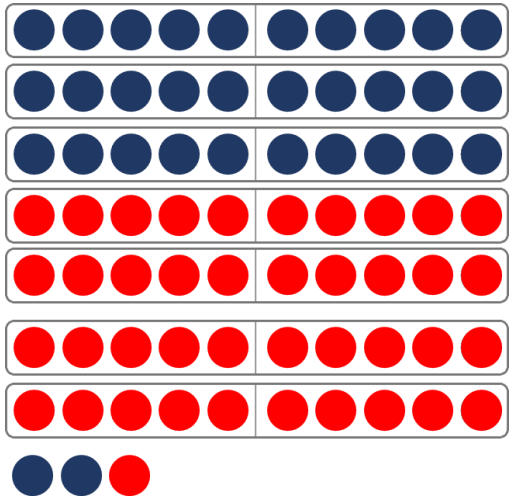

November 2022 © SchuMaS

Versuch es nochmal!

zurück

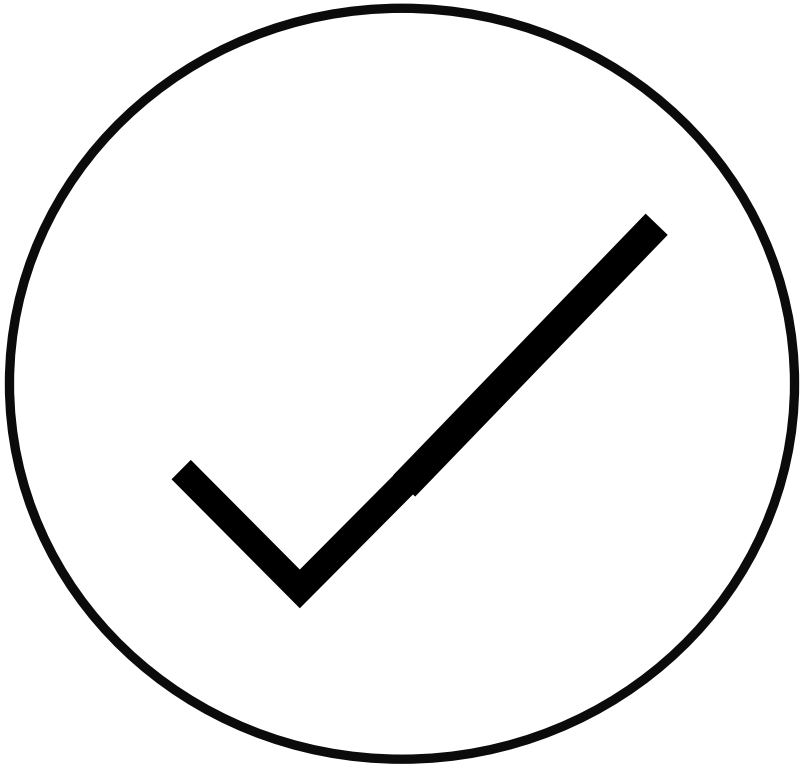

Prima!

zurück vor

$$33 + 19 = 52$$

$$33 + 20 = 53$$

$$53 - 1 = 52$$

Überlege:
Welches Bild passt?
Begründe.
Klicke an.

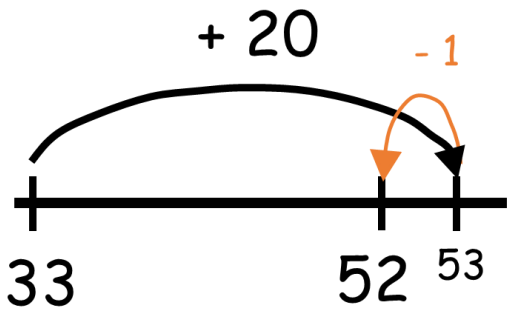

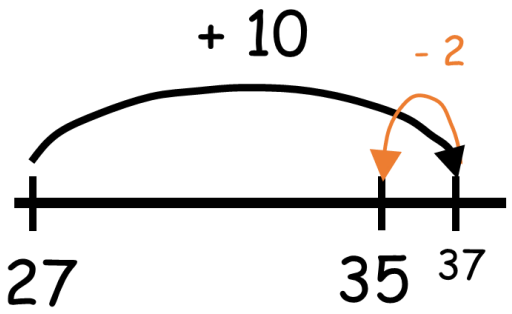

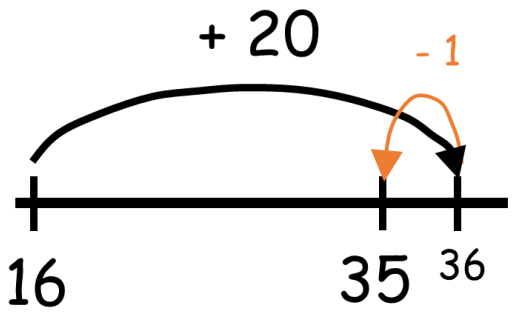

November 2022 © SchuMaS

Versuch es nochmal!

zurück

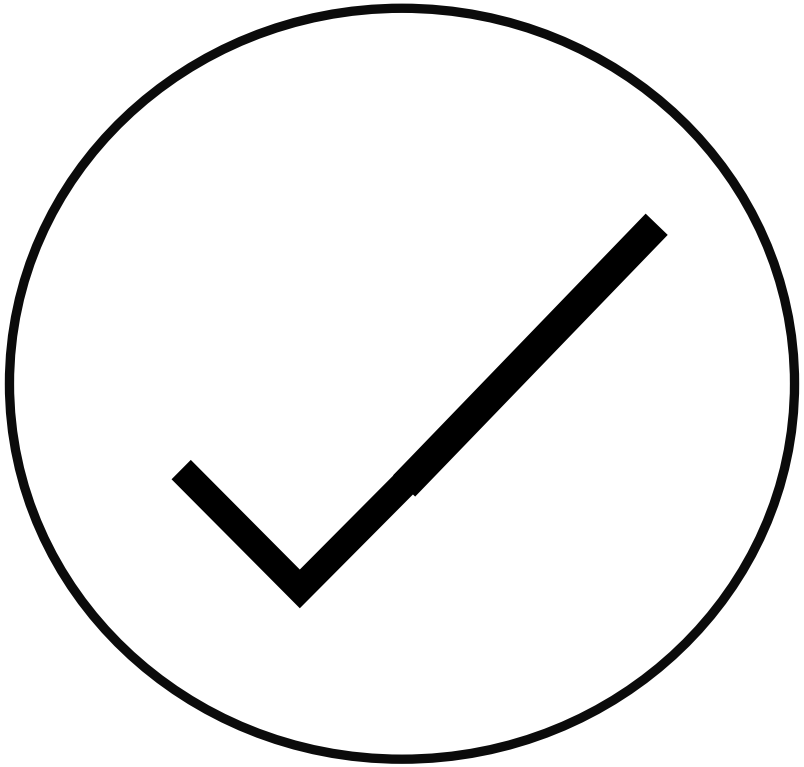

Prima!

zurück vor

$$21 + 55 = 76$$

$$20 + 50 = 70$$

$$1 + 5 = 6$$

Überlege:
Welches Bild passt?
Begründe.
Klicke an.

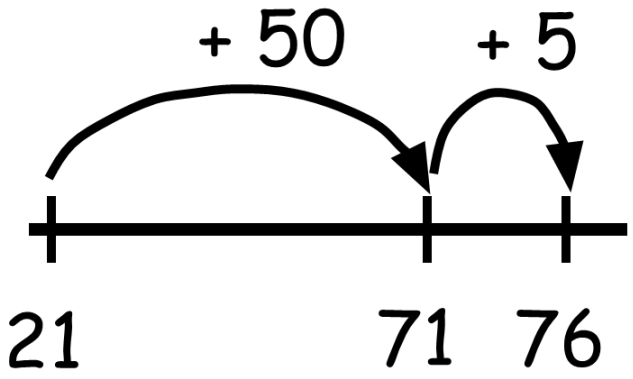

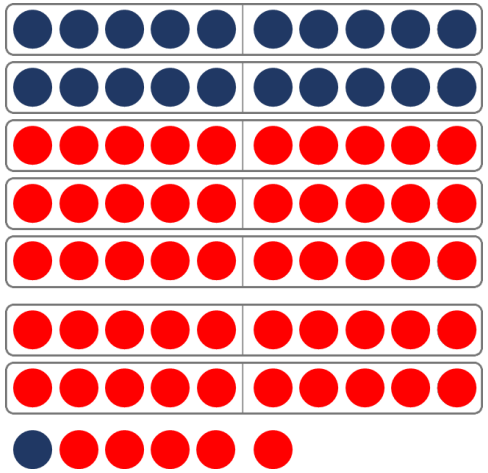

Versuch es nochmal!

zurück

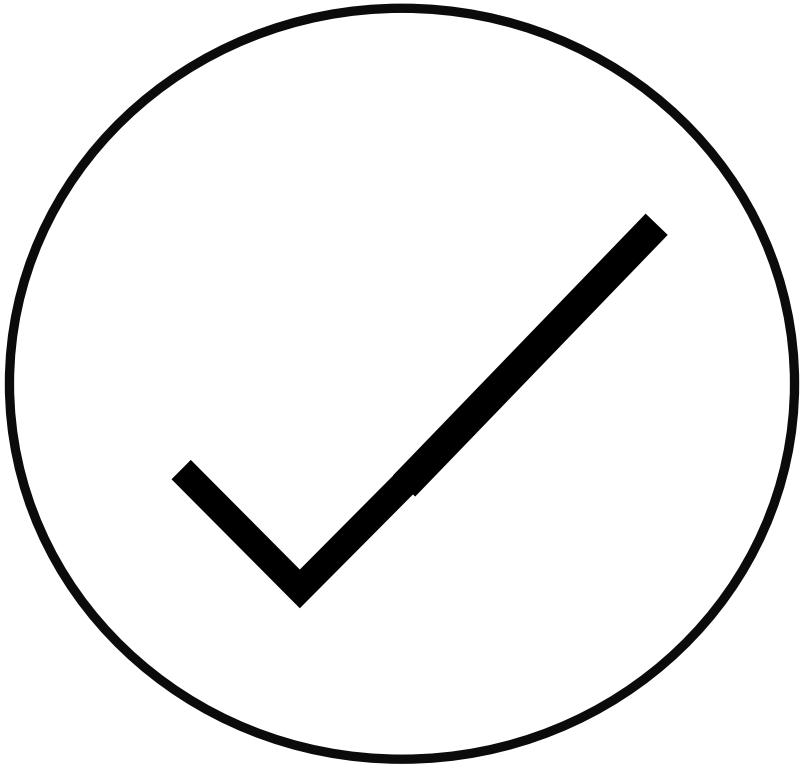

Prima!

zurück vor

$$44 + 35 = 79$$

$$44 + 30 = 74$$

$$74 + 5 = 79$$

Überlege:
Welches Bild passt?
Begründe.
Klicke an.

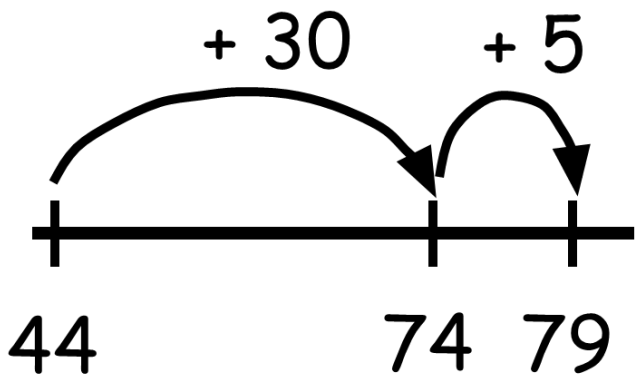

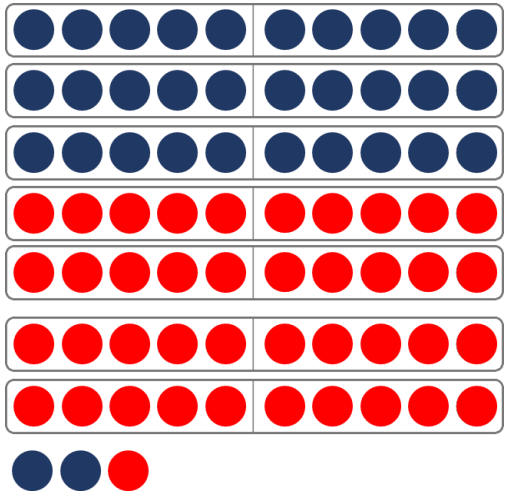

November 2022 © SchuMaS

Versuch es nochmal!

zurück

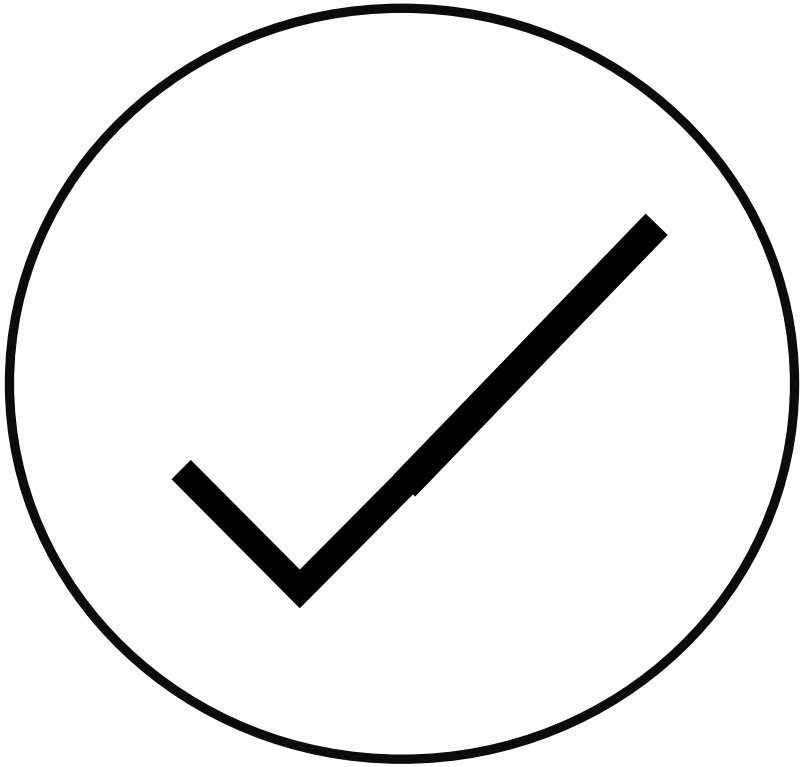

Prima!

zurück vor

$$33 + 19 = 52$$

$$33 + 20 = 53$$

$$53 - 1 = 52$$

Überlege:
Welches Bild passt?
Begründe.
Klicke an.

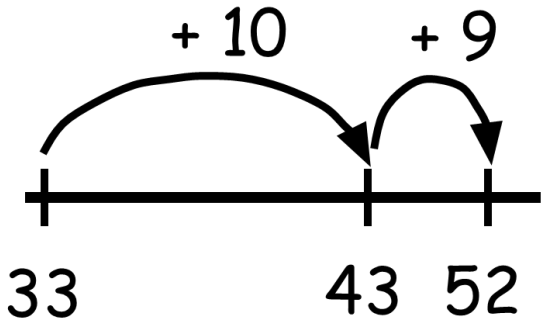

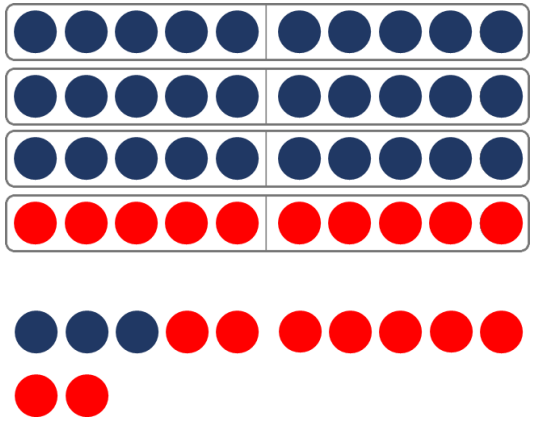

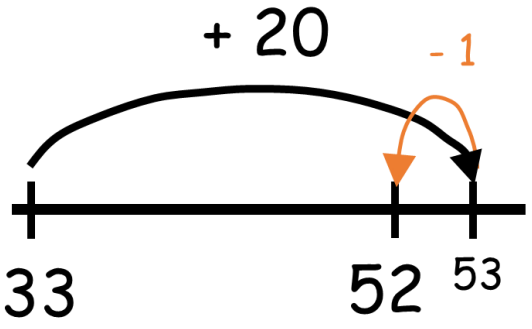

Versuch es nochmal!

zurück

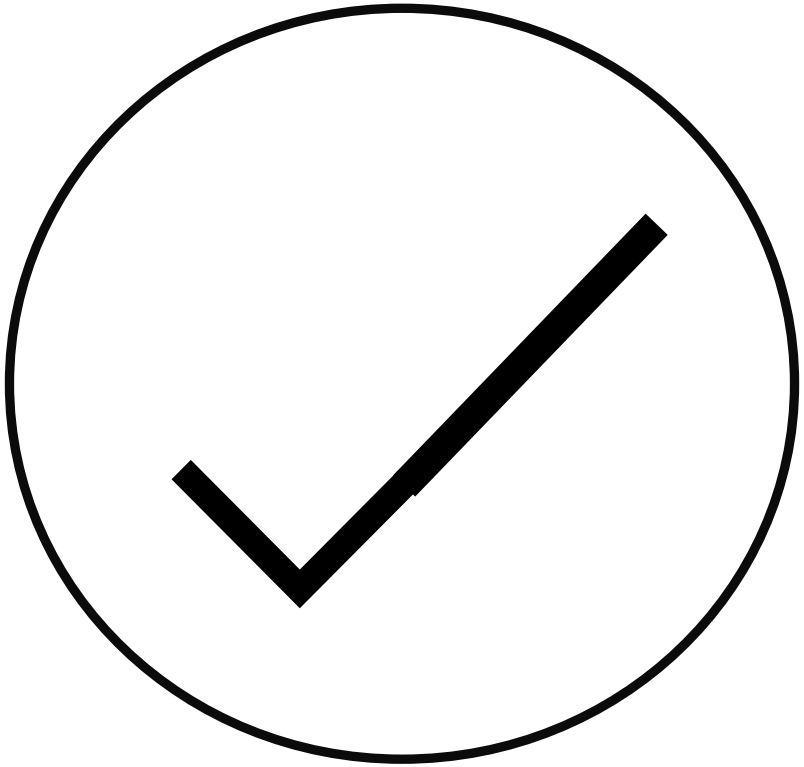

Prima!

zurück vor

Rechenwege

bei der Addition

Geschafft!!!
Das hast du toll gemacht!

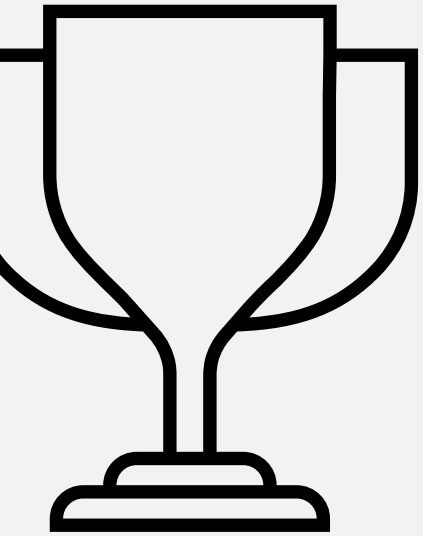

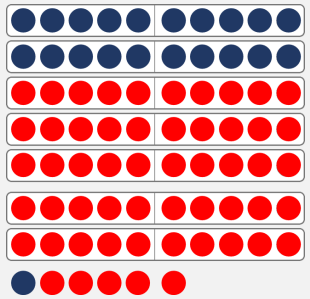

21 + 55 = 76

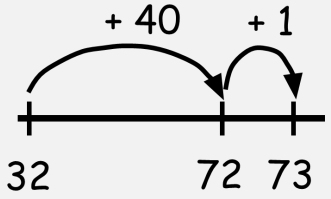

21 + 50 = 71

71 + 5 = 76

November 2022 © SchuMaS